Name:_____

Addition: Addition with Counting

Count and write the correct answer to the addition problem.

2 +3	4 +1
8 +2	5 +1

© Teach2Reach.com